**Cambridge International Examinations**
Cambridge International General Certificate of Secondary Education

**COMBINED SCIENCE** **0653/13**

Paper 1 Multiple Choice **May/June 2014**

**45 minutes**

Additional Materials: Multiple Choice Answer Sheet
Soft clean eraser
Soft pencil (type B or HB is recommended)

**READ THESE INSTRUCTIONS FIRST**

Write in soft pencil.
Do not use staples, paper clips, glue or correction fluid.
Write your name, Centre number and candidate number on the Answer Sheet in the spaces provided unless this has been done for you.
DO **NOT** WRITE IN ANY BARCODES.

There are **forty** questions on this paper. Answer **all** questions. For each question there are four possible answers **A**, **B**, **C** and **D**.
Choose the **one** you consider correct and record your choice in **soft pencil** on the separate Answer Sheet.

**Read the instructions on the Answer Sheet very carefully.**

Each correct answer will score one mark. A mark will not be deducted for a wrong answer.
Any rough working should be done in this booklet.
A copy of the Periodic Table is printed on page 20.
Electronic calculators may be used.

This document consists of **19** printed pages and **1** blank page.


© UCLES 2014


https://xtremepape.rs/

**1** What are characteristics of all living organisms?

**A** reproduction, nutrition, growth and sensitivity

**B** respiration, nutrition, digestion and photosynthesis

**C** respiration, nutrition, digestion and transpiration

**D** sensitivity, respiration, growth and photosynthesis

**2** Which statements about enzymes are correct?

1 Their activity is always increased at a higher temperature.

2 Their activity is affected by the pH of the solution they are in.

3 They are carbohydrates.

4 They function as biological catalysts.

**A** 1, 2 and 3 **B** 1, 3 and 4 **C** 1 and 4 **D** 2 and 4

**3**

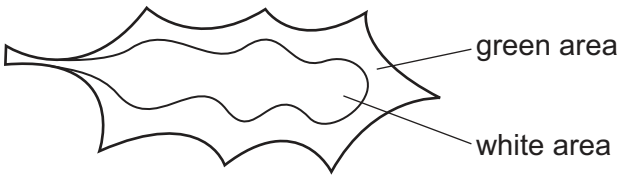

The diagram shows a leaf from a plant kept in the dark for 48 hours.

Which colours will be obtained if the leaf is then tested for starch with iodine solution?

| | green area | white area |
|---|---|---|
| **A** | blue-black | blue-black |
| **B** | blue-black | brown |
| **C** | brown | blue-black |
| **D** | brown | brown |

**4** What causes oxygen to diffuse into the blood from an alveolus in the lungs?

**A** The oxygen concentration in the alveolus is higher than in the atmosphere.

**B** The oxygen concentration in the alveolus is lower than in the blood.

**C** The oxygen concentration in the atmosphere is higher than the carbon dioxide concentration.

**D** The oxygen concentration in the blood is lower than in the alveolus.

© UCLES 2014


https://xtremepape.rs/

**5**

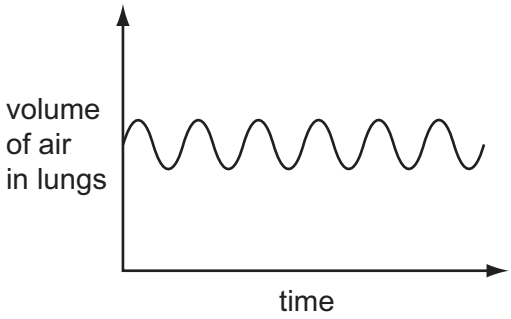

The graph shows the changes in volume of air in a person's lungs while at rest.

The person runs a race.

Which graph shows the changes in the volume of air immediately after the person finishes the race? All five graphs use the same scales.

**A**

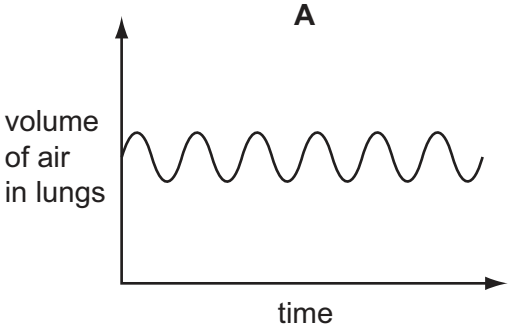


**B**

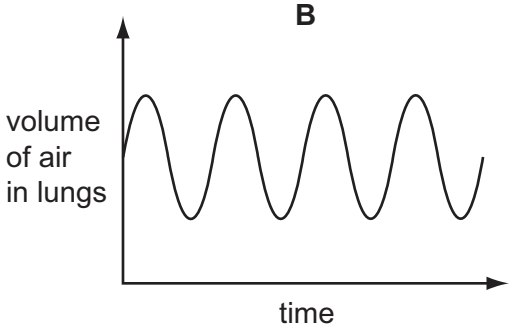


**C**

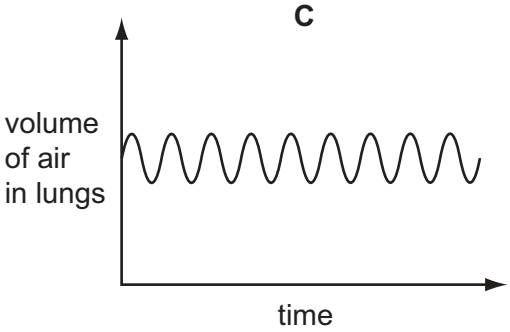


**D**

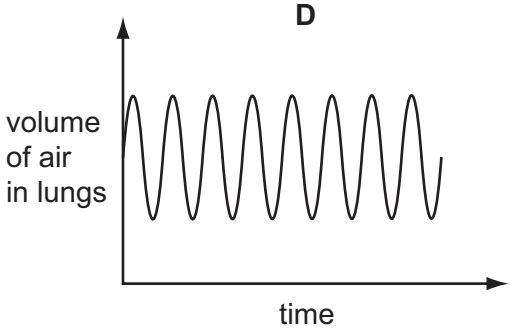




https://xtremepape.rs/

**6**

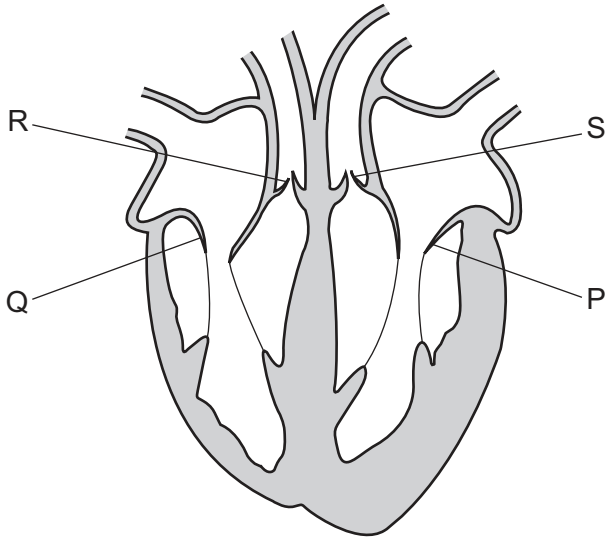

The diagram shows a section through the human heart. The four heart valves are labelled P, Q, R and S.

Which valves are open when the atria contract?

| | P | Q | R | S |
|---|---|---|---|---|
| **A** | ✓ | ✓ | ✗ | ✗ |
| **B** | ✓ | ✗ | ✓ | ✗ |
| **C** | ✗ | ✓ | ✗ | ✓ |
| **D** | ✗ | ✗ | ✓ | ✓ |

key
✓ = valve open
✗ = valve closed

**7** In which physical state is water when it is absorbed and when it is lost by a plant?

| | absorbed | lost |
|---|---|---|
| **A** | liquid | liquid |
| **B** | liquid | vapour |
| **C** | vapour | liquid |
| **D** | vapour | vapour |

**8** Which equation represents aerobic respiration?

**A** carbon dioxide + glucose → oxygen + water

**B** carbon dioxide + water → glucose + oxygen

**C** glucose + oxygen → carbon dioxide + water

**D** glucose + water → carbon dioxide + oxygen



https://xtremepape.rs/

**9** Which situation is most likely to cause an increase in the secretion of adrenaline?

**A** A person eats a meal rich in glucose.

**B** A person is awoken suddenly by thunder and lightning.

**C** A person's blood glucose level decreases because they have not eaten.

**D** A person's pulse rate falls while they are asleep.

**10** What is the function of the sepals in most insect-pollinated plants?

**A** to attract insects with colour

**B** to make nectar

**C** to manufacture pollen

**D** to protect flower buds

**11**

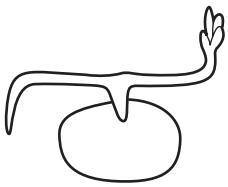

diagram 1

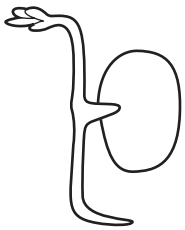

diagram 2

Diagram 1 shows a growing seedling after the first few days' growth.

The seedling was then rotated, held in the position shown in diagram 2 and placed in the dark for three days.

What is the shape of the seedling three days later?

**A**

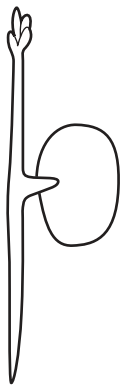

**B**

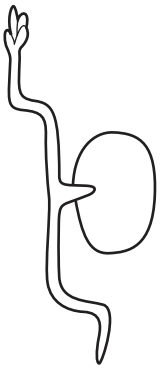

**C**

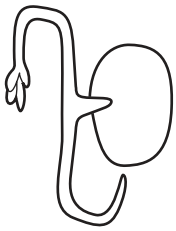

**D**

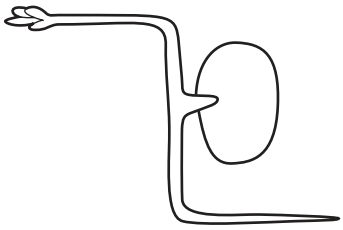



https://xtremepape.rs/

**12** Which process absorbs carbon dioxide from the atmosphere?

**A** combustion

**B** decay

**C** photosynthesis

**D** respiration

**13**

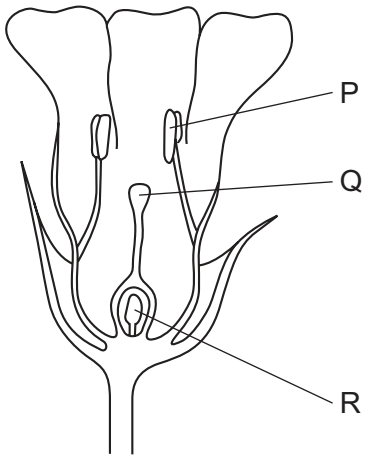

The diagram shows a section through a flower.

Where are the male and female gametes (sex cells) made?

| | male gametes | female gametes |
|---|---|---|
| **A** | P | Q |
| **B** | P | R |
| **C** | Q | P |
| **D** | Q | R |

**14** The table shows the formulae of three substances.

| substance | formula |
|---|---|
| methane | $CH_4$ |
| water | $H_2O$ |
| oxygen | $O_2$ |

Which statement is correct?

**A** Methane is made from five types of atom.

**B** Methane, water and oxygen are molecules.

**C** Only methane and water are molecules.

**D** Oxygen is made from two types of atom.



https://xtremepape.rs/

**15**

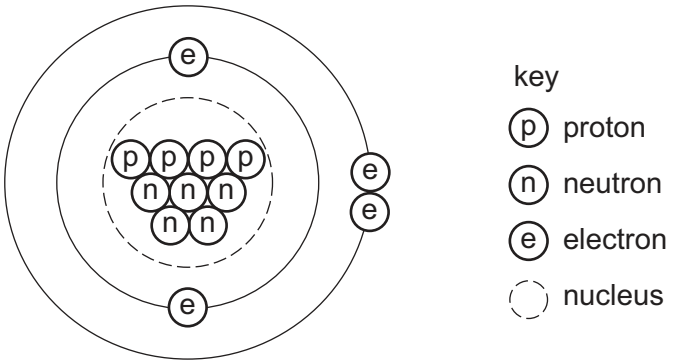

The diagram represents an atom.

What is the nucleon number of this atom?

**A** 2 **B** 4 **C** 9 **D** 13

**16** Sodium and fluorine react together violently to form sodium fluoride.

$$2Na + F_2 \rightarrow 2NaF$$

Which changes occur to each atom when sodium and fluorine react together?

| | sodium atom | fluorine atom |
|---|---|---|
| **A** | gains one electron | loses two electrons |
| **B** | gains two electrons | loses one electron |
| **C** | loses one electron | gains one electron |
| **D** | loses two electrons | gains two electrons |



https://xtremepape.rs/

**17**

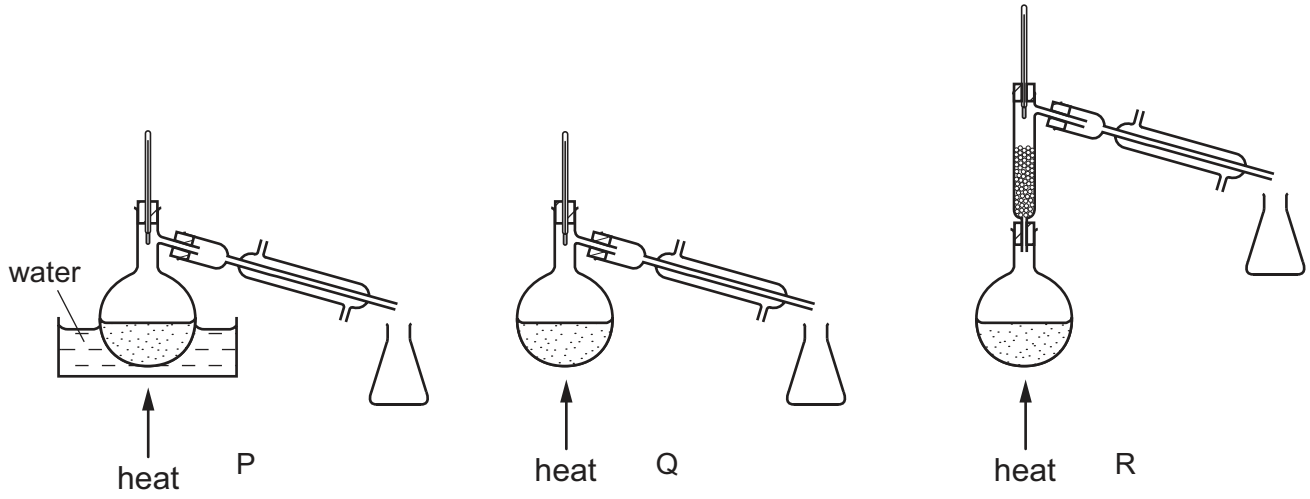

A mixture contains two liquids.

One liquid has a boiling point of 120 °C and the other boils at 160 °C.

They are separated by fractional distillation.

Which apparatus is used to separate the two liquids?

**A** P and Q **B** P only **C** Q only **D** R only

**18** A molecule of phosphoric acid contains three hydrogen atoms, one phosphorus atom and four oxygen atoms.

What is the formula of this molecule?

**A** $H_3PO_4$ **B** $H_3(PO)_4$ **C** $3HPO_4$ **D** $3HP_4O$

**19** The formula of the hydrocarbon octane is $C_8H_{18}$.

What are the products of complete combustion of octane?

**A** carbon and hydrogen

**B** carbon and water

**C** carbon dioxide and water

**D** carbon monoxide and water



https://xtremepape.rs/

**20**

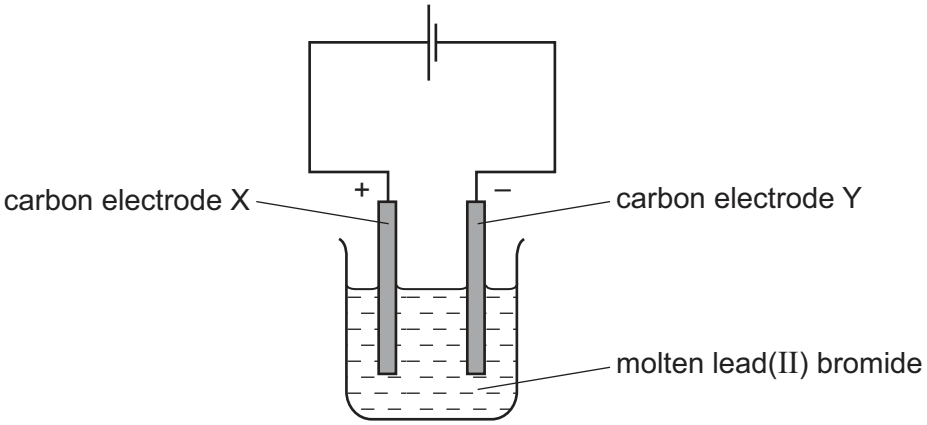

The diagram shows the electrolysis of molten lead(II) bromide.

Which statement is correct?

**A** Bromine is formed at electrode Y.

**B** Hydrogen is formed at electrode X.

**C** Lead is formed at electrode Y.

**D** Oxygen is formed at electrode X.

**21**

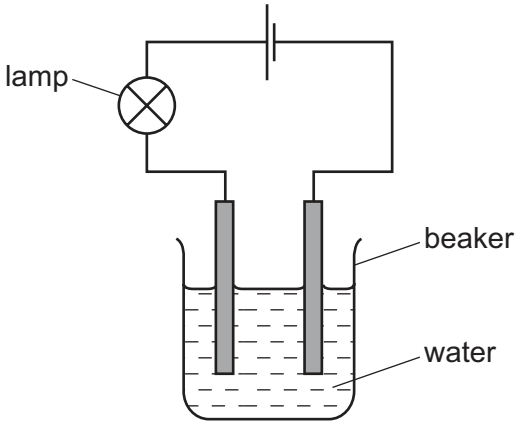

The apparatus shown is used to test a property of compound R.

The lamp does not light when the beaker contains pure water.

When compound R is dissolved in the water, the lamp lights.

Which statements about R are correct?

| | type of bonding | elements of compound R |
|---|---|---|
| **A** | covalent | a metal and a non-metal |
| **B** | covalent | non-metals only |
| **C** | ionic | non-metals only |
| **D** | ionic | a metal and a non-metal |



https://xtremepape.rs/

**22** Which substance does **not** react with dilute hydrochloric acid to form copper(II) chloride?

**A** copper

**B** copper carbonate

**C** copper hydroxide

**D** copper oxide

**23**

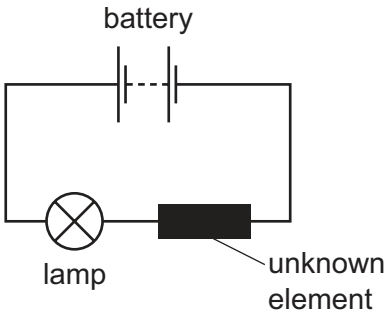

An unknown element is tested using the apparatus shown.

The lamp did not light.

Which statement about the element is correct?

**A** It is a Group I metal.

**B** It is an alloy.

**C** It is a non-metal.

**D** It is a transition element.

**24** Limestone chips react with hydrochloric acid.

Which change decreases the speed of the reaction?

**A** adding a catalyst

**B** decreasing the temperature

**C** increasing the concentration of hydrochloric acid

**D** using limestone powder



https://xtremepape.rs/

**25**

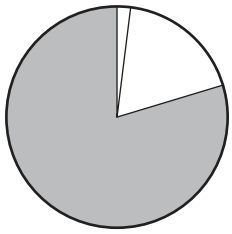

The diagram shows the composition of air.

Which gas is shown by the shaded part?

**A** carbon dioxide

**B** nitrogen

**C** noble gases

**D** oxygen

**26** Which statement describes a hydrocarbon?

**A** a compound that burns to form carbon dioxide and hydrogen

**B** a compound that contains carbon and hydrogen only

**C** a compound that only contains ionic bonds

**D** a compound that reacts easily with metals

**27** Magnesium can be used to extract iron from iron(III) oxide, $Fe_2O_3$ to give magnesium oxide and iron.

The equation for the reaction is shown.

$$2Mg + Fe_2O_3 \rightarrow Mg_2O_3 + 2Fe$$

Why is magnesium used in this reaction?

**A** It is less reactive than iron and oxidises iron(III) oxide.

**B** It is less reactive than iron and reduces iron(III) oxide.

**C** It is more reactive than iron and oxidises iron(III) oxide.

**D** It is more reactive than iron and reduces iron(III) oxide.



https://xtremepape.rs/

**28**

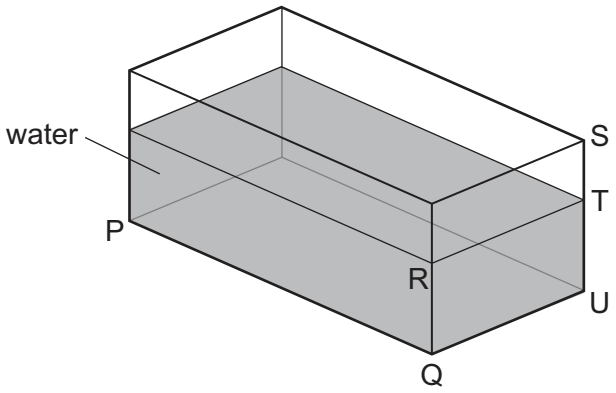

A glass tank contains some water.

Only the length PQ and the width QU of the tank are known.

Which other distance must be known to calculate the volume of the water?

**A** RT **B** ST **C** SU **D** TU

**29**

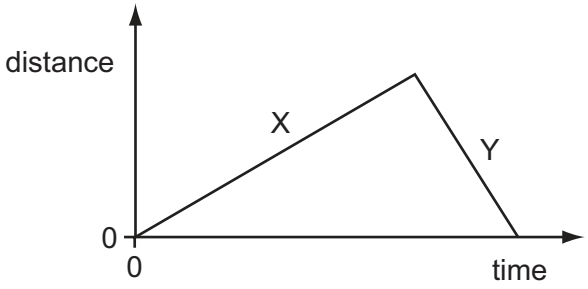

The distance / time graph shows the motion of a car.

Which row describes the speed of the car in section X and the speed of the car in section Y of the graph?

| | speed in section X | speed in section Y |
|---|---|---|
| **A** | constant | constant |
| **B** | constant | decreasing |
| **C** | increasing | constant |
| **D** | increasing | decreasing |



https://xtremepape.rs/

**30** A worker on a building site lifts a heavy concrete block onto a lorry.
He then lifts a lighter block the same distance in the same time.

Which row about the work done and the power exerted is correct?

| | work done in lifting the blocks | power exerted by worker |
|---|---|---|
| **A** | less for the lighter block | less for the lighter block |
| **B** | less for the lighter block | the same for both blocks |
| **C** | more for the lighter block | more for the lighter block |
| **D** | the same for both blocks | more for the lighter block |

**31**

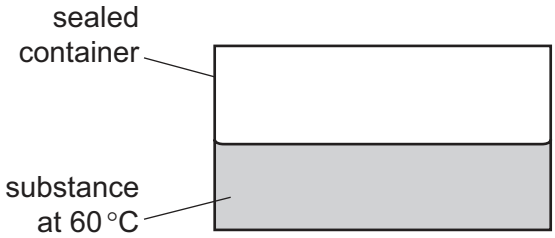

A substance has a melting point of -114 °C and a boiling point of 79 °C. Some of the substance is placed in a container that is then sealed.

The substance and the sealed container are kept at a temperature of 60 °C for several hours.

In which state or states is the substance after this time?

**A** solid only

**B** solid and liquid

**C** liquid only

**D** liquid and gas



https://xtremepape.rs/

**32** A solar panel is used to heat water. The hot water is then stored in a water tank. Water stored in the water tank is returned to the solar panel for further heating when the water cools. There is no pump to move the hot water to the water tank and the cooler water back to the panel.

Which arrangement enables the hot water from the solar panel to move freely to the water tank and the cooler water to return to the solar panel?

**A**

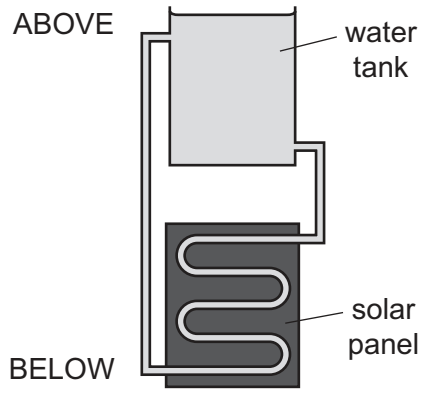


**B**

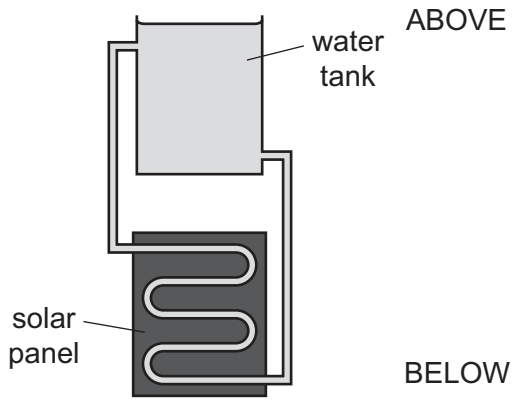


**C**

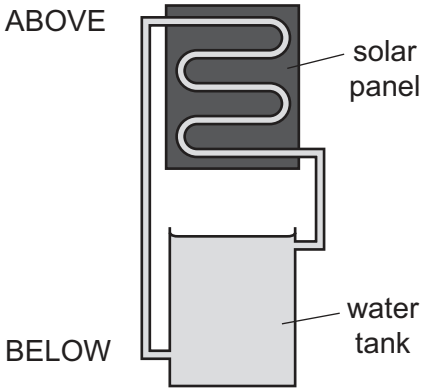


**D**

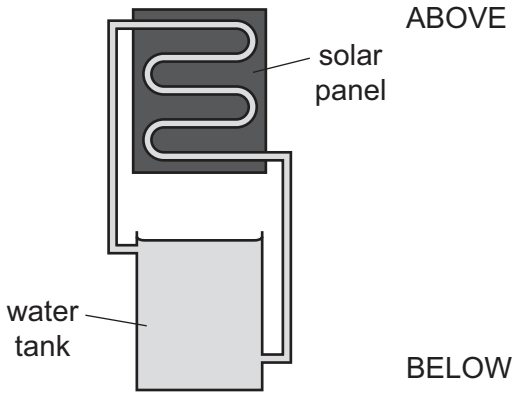




https://xtremepape.rs/

**33**

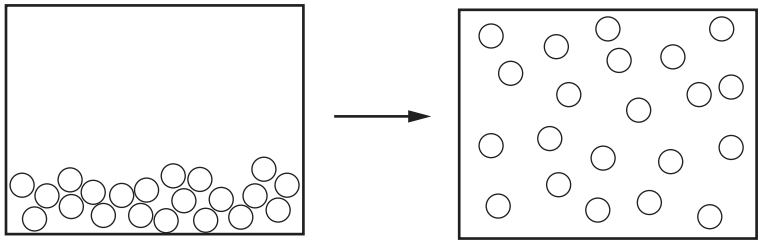

The diagram shows how the arrangement of the atoms in a substance changes during a change of state.

Which change of state is shown?

**A** gas to liquid

**B** liquid to gas

**C** liquid to solid

**D** solid to liquid

**34**

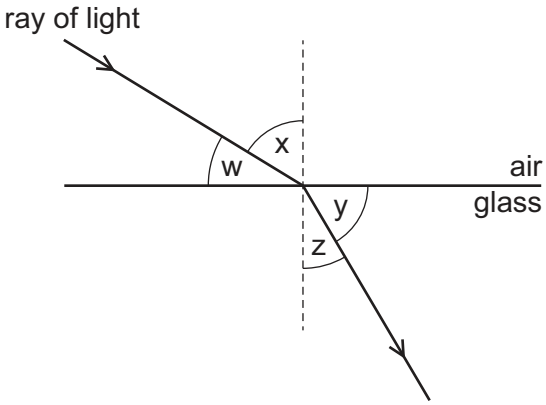

The diagram shows a ray of light passing from air into glass.

Which labelled angles are the angle of incidence and the angle of refraction?

| | angle of incidence | angle of refraction |
|---|---|---|
| **A** | w | y |
| **B** | w | z |
| **C** | x | y |
| **D** | x | z |



https://xtremepape.rs/

**35** The diagram shows the electromagnetic spectrum.

| | | | | | | |
|---|---|---|---|---|---|---|
| radio waves | microwaves | infra-red waves | visible light | ultraviolet waves | X-rays | gamma rays |

Which statement about electromagnetic waves is correct?

**A** Microwaves are used in television remote controllers.

**B** Microwaves have larger wavelengths than visible light.

**C** Radio waves are used to send television signals from satellites to Earth.

**D** Radio waves have higher frequencies than X-rays.

**36**

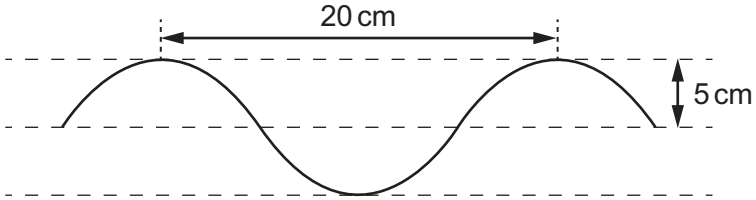

The diagram shows a section of a rope.

Four waves pass along the rope every second.

Each wave travels 80 cm in one second.

What is the speed of the wave?

**A** 4.0 cm / s **B** 5.0 cm / s **C** 20 cm / s **D** 80 cm / s

**37**

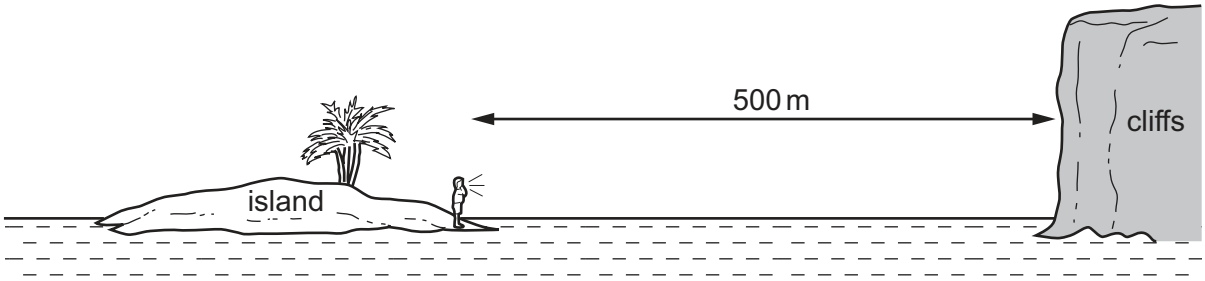

A boy on an island is 500 m from some cliffs.

He shouts and he hears an echo from the cliffs.

Sound travels at 340 m / s through the air.

What is the time interval between when the boy shouts and when he hears the echo?

**A** $\frac{500}{340}$ s **B** $\frac{2 \times 500}{340}$ s **C** $\frac{340}{500}$ s **D** $\frac{2 \times 340}{500}$ s



https://xtremepape.rs/

**38** Which group contains a material that prevents electrical charge from flowing through it?

**A** aluminium, copper, mercury

**B** brass, nickel, steel

**C** glass, gold, zinc

**D** silver, iron, lead

**39**

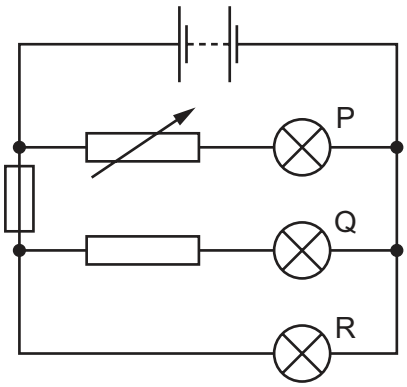

The diagram shows a circuit containing three lamps P, Q and R.

All the lamps are lit.

The fuse melts (blows).

Which lamps go out?

**A** P and Q **B** P only **C** Q and R **D** Q only



https://xtremepape.rs/

**40** Which circuit can be used to determine the resistance of resistor R?

**A**

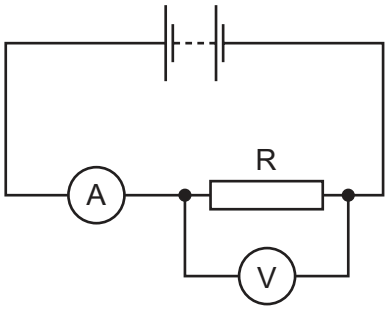


**B**

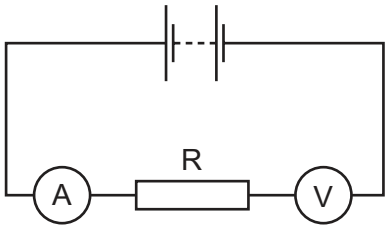


**C**

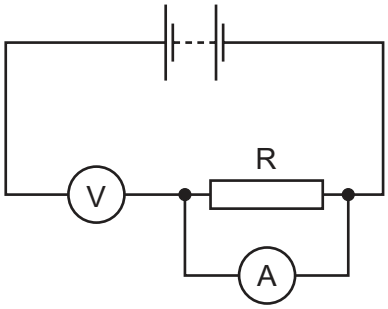


**D**

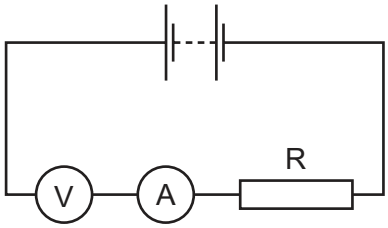




https://xtremepape.rs/

**BLANK PAGE**



https://xtremepape.rs/

# DATA SHEET
## The Periodic Table of the Elements

| Group I | Group II | | | | | | | | | | | Group III | Group IV | Group V | Group VI | Group VII | Group 0 |
|---|---|---|---|---|---|---|---|---|---|---|---|---|---|---|---|---|---|
| | | | | | | | 1 **H** Hydrogen 1 | | | | | | | | | | 4 **He** Helium 2 |
| 7 **Li** Lithium 3 | 9 **Be** Beryllium 4 | | | | | | | | | | | 11 **B** Boron 5 | 12 **C** Carbon 6 | 14 **N** Nitrogen 7 | 16 **O** Oxygen 8 | 19 **F** Fluorine 9 | 20 **Ne** Neon 10 |
| 23 **Na** Sodium 11 | 24 **Mg** Magnesium 12 | | | | | | | | | | | 27 **Al** Aluminium 13 | 28 **Si** Silicon 14 | 31 **P** Phosphorus 15 | 32 **S** Sulfur 16 | 35.5 **Cl** Chlorine 17 | 40 **Ar** Argon 18 |
| 39 **K** Potassium 19 | 40 **Ca** Calcium 20 | 45 **Sc** Scandium 21 | 48 **Ti** Titanium 22 | 51 **V** Vanadium 23 | 52 **Cr** Chromium 24 | 55 **Mn** Manganese 25 | 56 **Fe** Iron 26 | 59 **Co** Cobalt 27 | 59 **Ni** Nickel 28 | 64 **Cu** Copper 29 | 65 **Zn** Zinc 30 | 70 **Ga** Gallium 31 | 73 **Ge** Germanium 32 | 75 **As** Arsenic 33 | 79 **Se** Selenium 34 | 80 **Br** Bromine 35 | 84 **Kr** Krypton 36 |
| 85 **Rb** Rubidium 37 | 88 **Sr** Strontium 38 | 89 **Y** Yttrium 39 | 91 **Zr** Zirconium 40 | 93 **Nb** Niobium 41 | 96 **Mo** Molybdenum 42 | **Tc** Technetium 43 | 101 **Ru** Ruthenium 44 | 103 **Rh** Rhodium 45 | 106 **Pd** Palladium 46 | 108 **Ag** Silver 47 | 112 **Cd** Cadmium 48 | 115 **In** Indium 49 | 119 **Sn** Tin 50 | 122 **Sb** Antimony 51 | 128 **Te** Tellurium 52 | 127 **I** Iodine 53 | 131 **Xe** Xenon 54 |
| 133 **Cs** Caesium 55 | 137 **Ba** Barium 56 | 139 **La** Lanthanum 57 * | 178 **Hf** Hafnium 72 | 181 **Ta** Tantalum 73 | 184 **W** Tungsten 74 | 186 **Re** Rhenium 75 | 190 **Os** Osmium 76 | 192 **Ir** Iridium 77 | 195 **Pt** Platinum 78 | 197 **Au** Gold 79 | 201 **Hg** Mercury 80 | 204 **Tl** Thallium 81 | 207 **Pb** Lead 82 | 209 **Bi** Bismuth 83 | **Po** Polonium 84 | **At** Astatine 85 | **Rn** Radon 86 |
| **Fr** Francium 87 | 226 **Ra** Radium 88 | 227 **Ac** Actinium 89 † | | | | | | | | | | | | | | | |

| | | | | | | | | | | | | | |
|---|---|---|---|---|---|---|---|---|---|---|---|---|---|
| 140 **Ce** Cerium 58 | 141 **Pr** Praseodymium 59 | 144 **Nd** Neodymium 60 | **Pm** Promethium 61 | 150 **Sm** Samarium 62 | 152 **Eu** Europium 63 | 157 **Gd** Gadolinium 64 | 159 **Tb** Terbium 65 | 162 **Dy** Dysprosium 66 | 165 **Ho** Holmium 67 | 167 **Er** Erbium 68 | 169 **Tm** Thulium 69 | 173 **Yb** Ytterbium 70 | 175 **Lu** Lutetium 71 |
| 232 **Th** Thorium 90 | **Pa** Protactinium 91 | 238 **U** Uranium 92 | **Np** Neptunium 93 | **Pu** Plutonium 94 | **Am** Americium 95 | **Cm** Curium 96 | **Bk** Berkelium 97 | **Cf** Californium 98 | **Es** Einsteinium 99 | **Fm** Fermium 100 | **Md** Mendelevium 101 | **No** Nobelium 102 | **Lr** Lawrencium 103 |

*58-71 Lanthanoid series
†90-103 Actinoid series

Key

| a | |
|---|---|
| **X** | a = relative atomic mass |
| | **X** = atomic symbol |
| b | b = proton (atomic) number |

The volume of one mole of any gas is 24 $dm^3$ at room temperature and pressure (r.t.p.).

Permission to reproduce items where third-party owned material protected by copyright is included has been sought and cleared where possible. Every reasonable effort has been made by the publisher (UCLES) to trace copyright holders, but if any items requiring clearance have unwittingly been included, the publisher will be pleased to make amends at the earliest possible opportunity.

Cambridge International Examinations is part of the Cambridge Assessment Group. Cambridge Assessment is the brand name of University of Cambridge Local Examinations Syndicate (UCLES), which is itself a department of the University of Cambridge.

© UCLES 2014



https://xtremepape.rs/